REGENT STUDIES
Focused education on life's walk!
www.regentstudies.com

Light and Dark
Challenge Cards

Light and Dark

1.

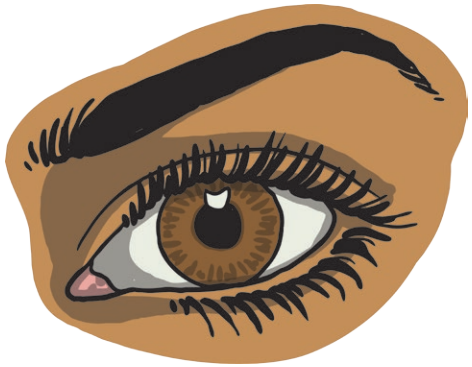

How many light sources can you see in the room you are in?

Light and Dark

2.

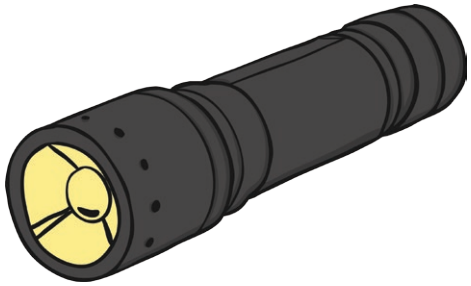

What light sources can you see?

Light and Dark

3.

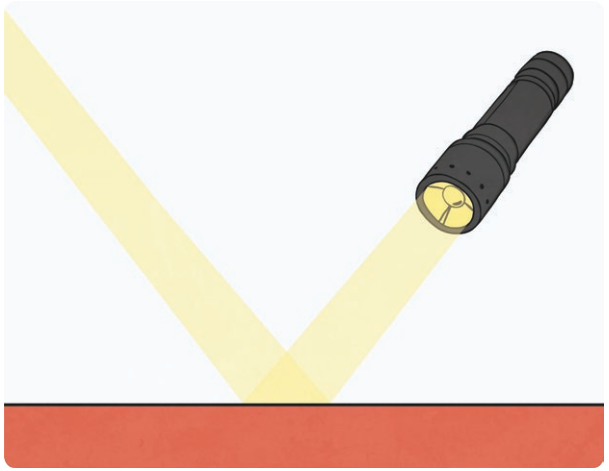

Name 5 things in the room which reflect light.

4.

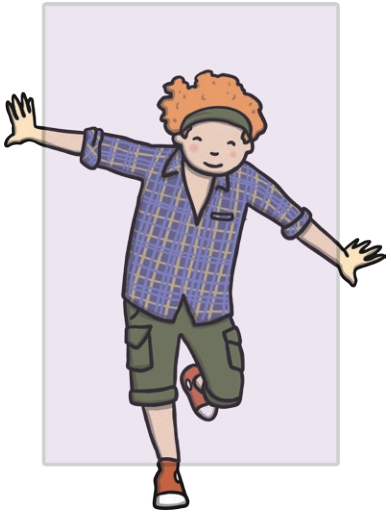

Find 5 things which are transparent.

Light and Dark

5.

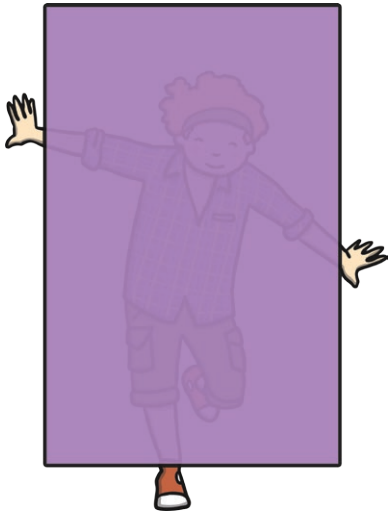

How many translucent objects can you find?

Light and Dark

6.

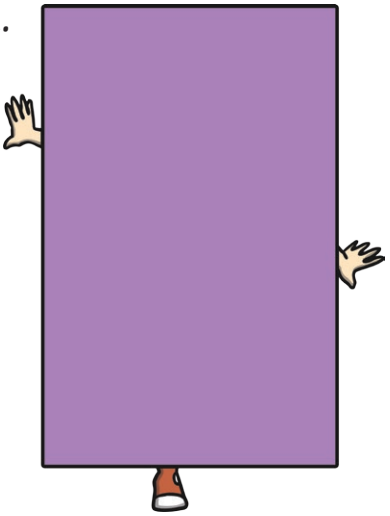

Count how many opaque objects are right in front of you.

Light and Dark

7.

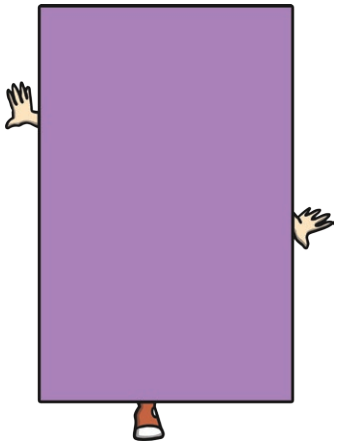

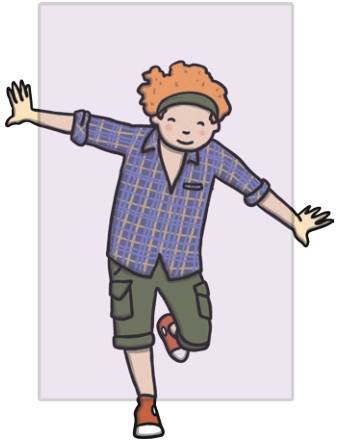

Think of one thing an opaque object can do which a transparent one cannot.

8.

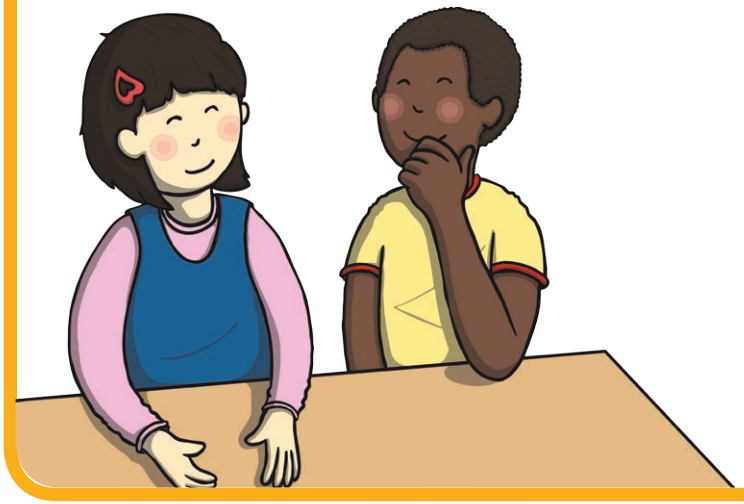

Think of 3 light sources you cannot see in the room.

Light and Dark

9.

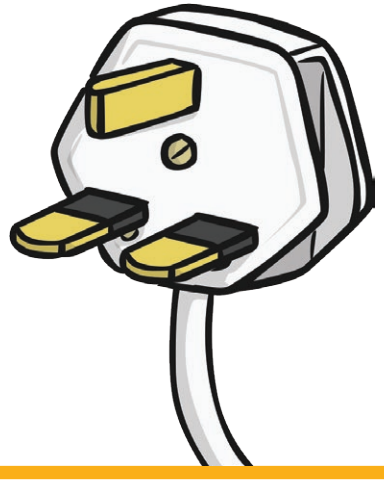

How many light sources can you think of, which need electricity to work?

Light and Dark

10.

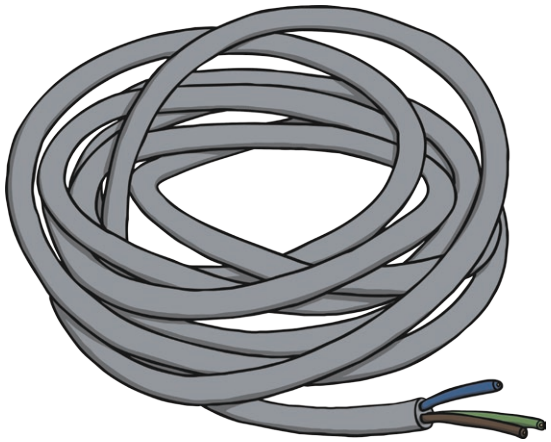

How many places can you see where electricity would be present?

Light and Dark

11.

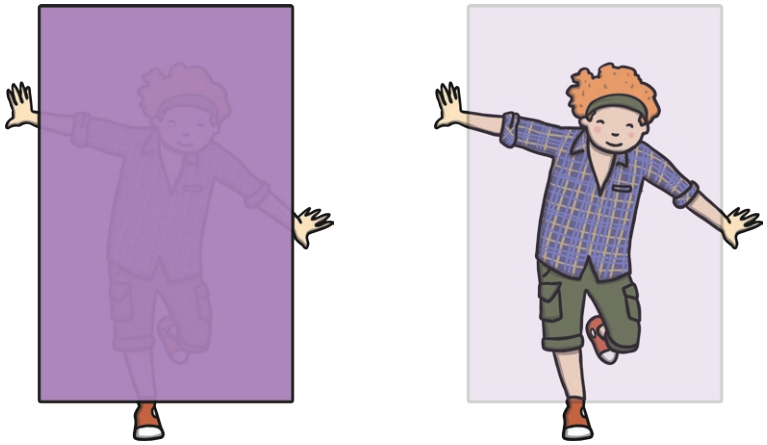

What is the difference between a translucent and transparent object?

12.

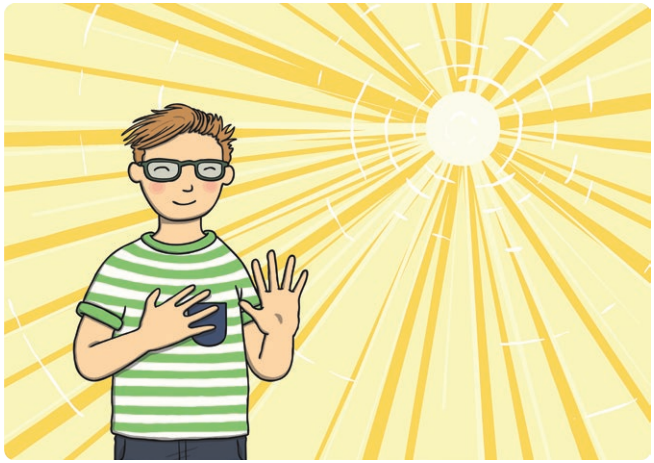

Can you see anything that needs light to grow?

Light and Dark

13.

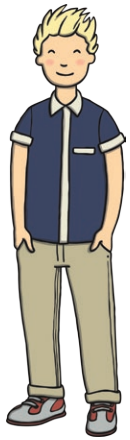

Can you think of a light source which a person doesn't need to do anything to, to make it light?

Light and Dark

14.

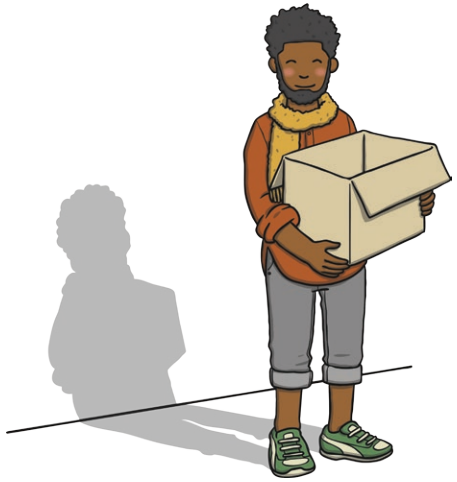

Explain how a shadow is made.

Light and Dark

15.

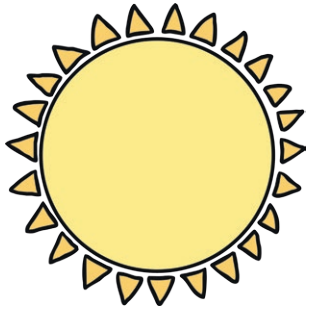

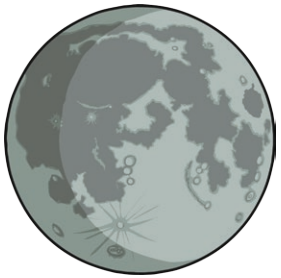

Compare the Sun and the Moon.